*(University of Choice)*

# MASINDE MULIRO UNIVERSITY OF SCIENCE AND TECHNOLOGY (MMUST)

**(Main Campus)**

**UNIVERSITY EXAMINATIONS**

**2019/2020 ACADEMIC YEAR**

**FOURTH YEAR FIRST SEMESTER EXAMINATIONS**

**FOR THE DEGREE OF**

**BACHELOR OF SCIENCE IN CIVIL AND STRUCTURAL ENGINEERING**

**COURSE CODE:** CSE 421

**COURSE TITLE:** FOUNDATION ENGINEERING

**DATE: TUESDAY 14TH JANUARY 2020 TIME: 12.00 – 2.00 PM**

---

**Instructions to Candidates**

- This paper contains FOUR (4) questions
- Answer ALL questions in Section A and **ANY** TWO (2) in Section B

MMUST observes ZERO tolerance to examination cheating

This Paper Consists of 4 Printed Pages. Please Turn Over ⟶

**SECTION A: Answer ALL questions [30 *Marks*]**

## Question One

a) Explain limitations of shallow foundations. **[ 4 Marks ]**

b) State assumptions of Terzaghi bearing capacity Theory and explain how Meyerhof theory addressed this limitations **[ 3 Marks ]**

c) Illustrate circumstances under which you will recommend the following types of foundations

   i. Isolated Pad footing **[ 2 Marks ]**

   ii. Rectangular Combined footing **[ 3 Marks ]**

   iii. Trapezoidal Combined footing **[ 3 Marks ]**

   iv. Strap Footing **[ 4 Marks ]**

   v. Raft Foundation **[ 4 Marks ]**

   vi. Pile Foundation **[ 3 Marks ]**

d) A raft foundation is to be designed for a 36m*60m building with a total loading of $2.5*10^5$kN. The density of clay soil is 1840kg/$m^3$. What should be the raft depth, $D_f$, for full compensation? **[ 4 Marks ]**

**SECTION B (Answer TWO questions)**

## Question two

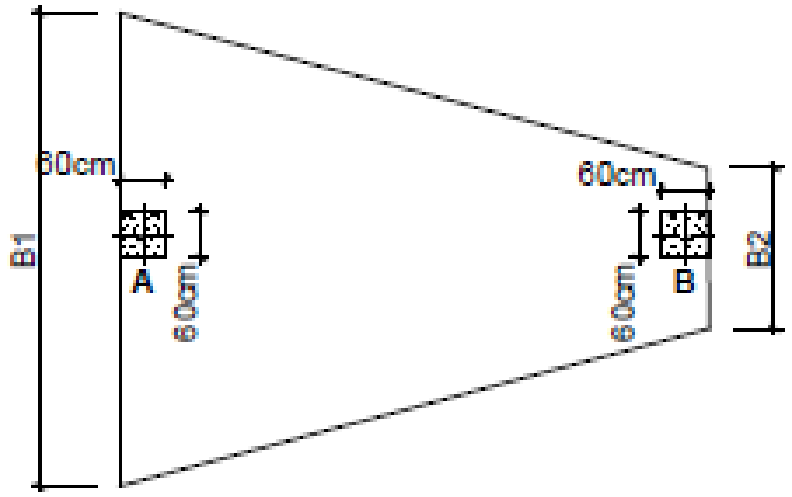

**Fig Q2**

**Question Three**

Find the Dimensions of the trapezoidal combined footing for the columns A and B that spaced 4.0m center to center, column A is 60cm x 60cm carrying dead loads of 700kN and 400kN live load and column B is 60cm x 60cm carrying 450kN dead load and 200kN live loads. Allowable net bearing capacity $(q_{all})_{net}$=200kN/$m^2$**[ 20 Marks ].**

For the shown mat foundation (fig.Q3), If the soil allowable net bearing capacity $q_{all,net}$=100 kN/m$^2$ and the loads on columns and their dimensions are given in the table below. Check the adequacy of the foundation dimensions. **[20 Marks]**

| | **Interior Columns** | **Edge Columns** | **Corner Columns** |
|---|---|---|---|
| Column Dimensions | 60cm X 40cm | 60cm X 40cm | 60cm X 40cm |
| Dead Loads | 1200kN | 700kN | 400kN |
| Live Loads | 600kN | 500kN | 200kN |

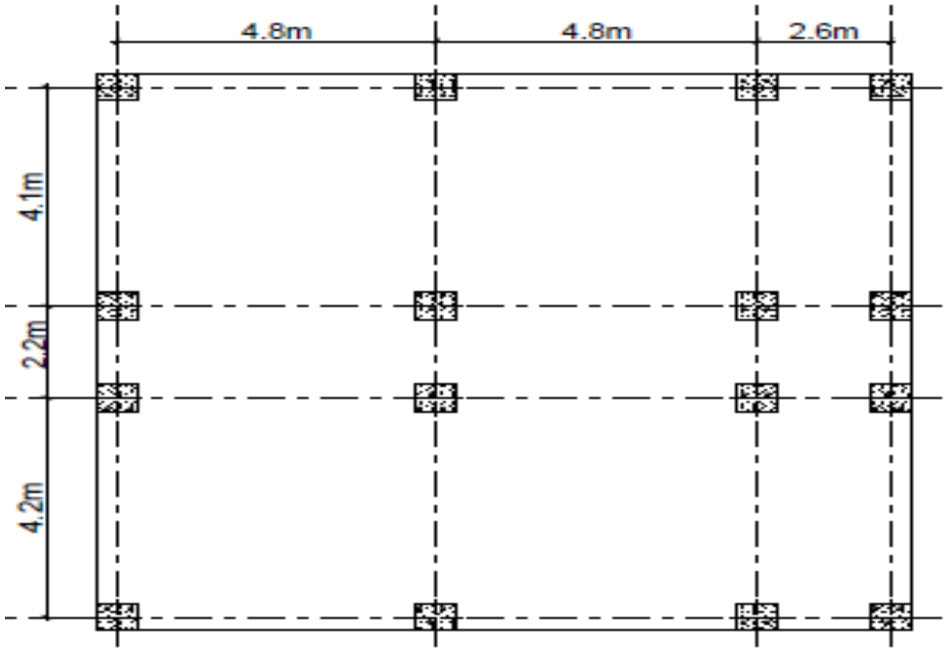


**Fig Q3**

**Question Four**

Determine the dimensions of a strap footing to support two columns that are spaced 4.4m center to center. The exterior column is 60 cm X 60 cm carrying 2000kN load and interior column is 70cm X 70cm carrying 2600kN load. The soil has a net allowable bearing pressure 300kN/m$^{2.}$

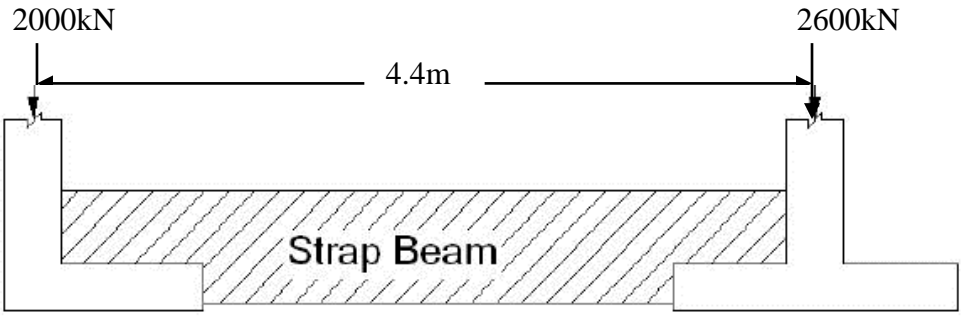


**Fig Q4**

**EQUATIONS SHEET**

1. $$q_{\max} = \frac{R}{B \times L}\left(1 + \frac{6e}{L}\right) \quad q_{\min} = \frac{R}{B \times L}\left(1 - \frac{6e}{L}\right)$$

2. $$\overline{X} = \frac{L}{3}\left(\frac{B_1 + 2B_2}{B_1 + B_2}\right)$$

3. $$\Delta\sigma = \frac{P}{A} - \gamma D_f$$

4. $$q = \frac{\sum Q_i}{A_{mat}} \pm \frac{M_y}{I_Y} X \pm \frac{M_X}{I_X} Y$$